Number line - decimals

Name:	Class:	Date:

Mark	/ 12	%

1)

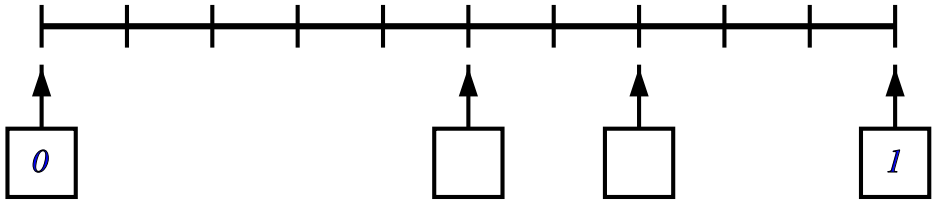

Write in the missing numbers [1]

2)

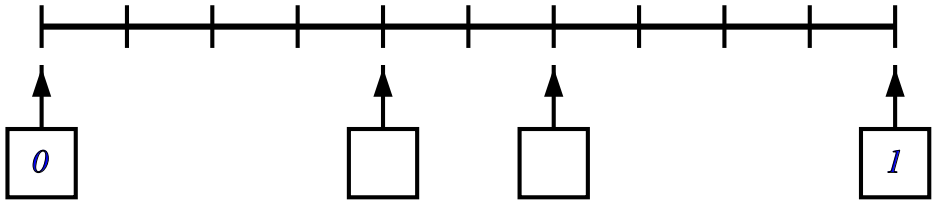

Write in the missing numbers [1]

3)

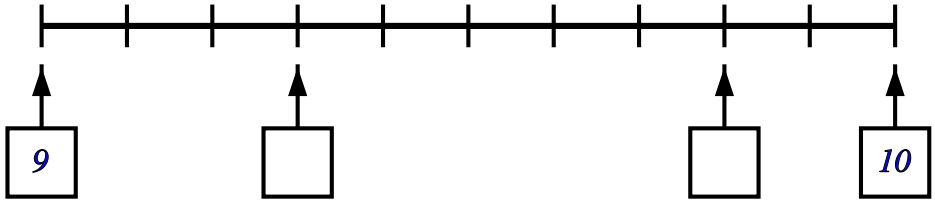

Write in the missing numbers [1]

Copyright Mathster.com 2014. Licensed by Your School with permission to redistribute

4)

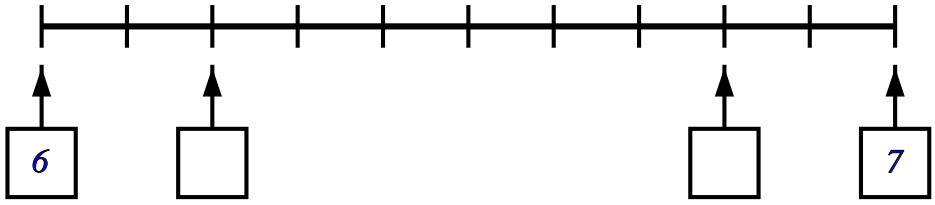

Write in the missing numbers [1]

5)

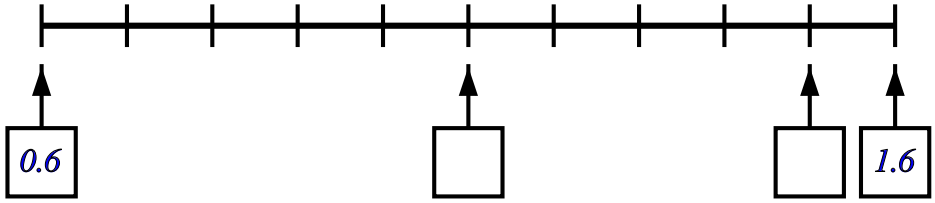

Write in the missing numbers [1]

6)

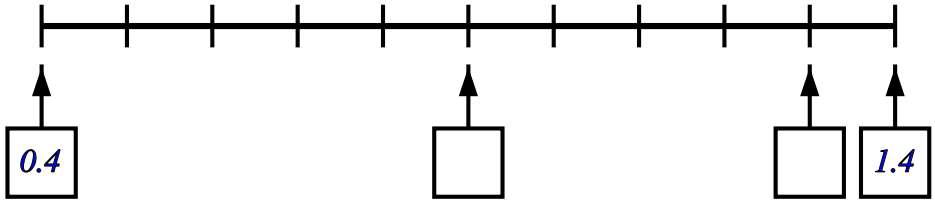

Write in the missing numbers [1]

7)

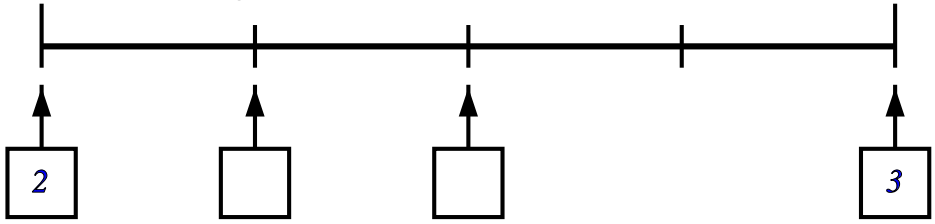

Write in the missing numbers [1]

Copyright Mathster.com 2014. Licensed by Your School with permission to redistribute

8)

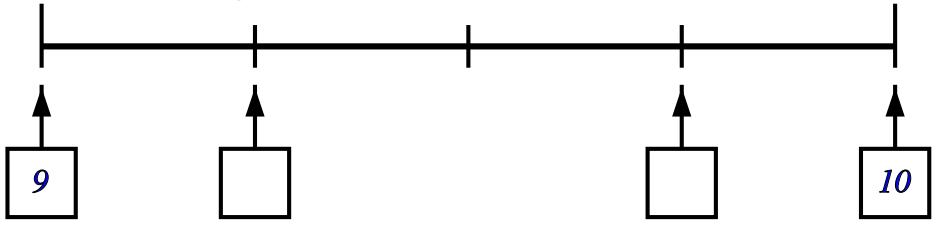

Write in the missing numbers [1]

9)

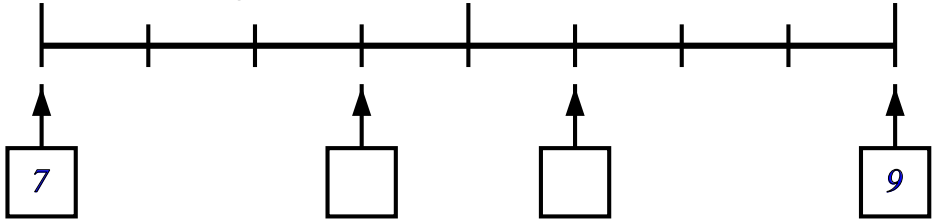

Write in the missing numbers [1]

10)

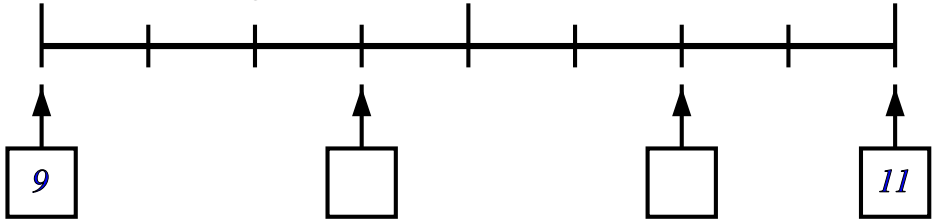

Write in the missing numbers [1]

11)

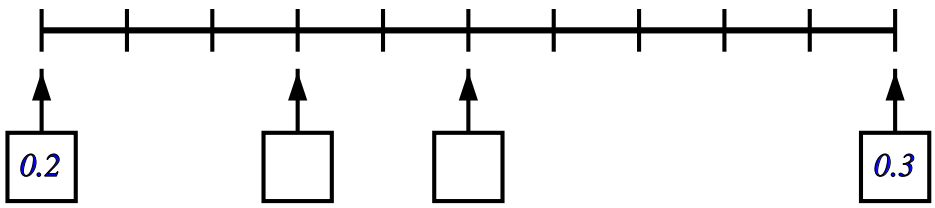

Write in the missing numbers [1]

Copyright Mathster.com 2014. Licensed by Your School with permission to redistribute

12)

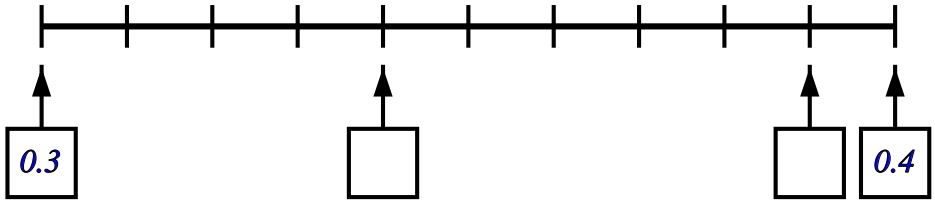

Write in the missing numbers [1]

Copyright Mathster.com 2014. Licensed by Your School with permission to redistribute

Solutions for the assessment Number line - decimals

1) missing numbers are 0.5 and 0.7

2) missing numbers are 0.4 and 0.6

3) missing numbers are 9.3 and 9.8

4) missing numbers are 6.2 and 6.8

5) missing numbers are 1.1 and 1.5

6) missing numbers are 0.9 and 1.3

7) missing numbers are 2.25 and 2.5

8) missing numbers are 9.25 and 9.75

9) missing numbers are 7.75 and 8.25

10) missing numbers are 9.75 and 10.5

11) missing numbers are 0.23 and 0.25

12) missing numbers are 0.34 and 0.39

Copyright Mathster.com 2014. Licensed by Your School with permission to redistribute